Make equal groups

1 Complete the sentences.

a)

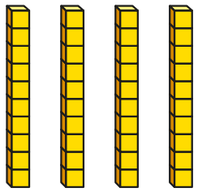

There are 4 equal groups of 10

There are 4 tens.

b)

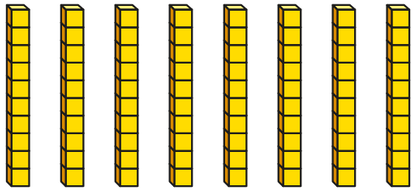

There are 8 equal groups of 10

There are 8 tens.

c)

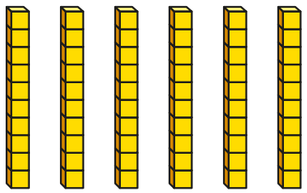

There are 6 tens.

2 The ten frames show equal groups.

a)

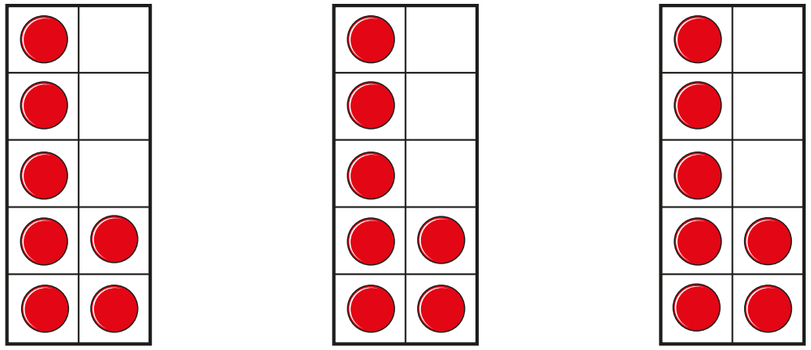

There are 3 equal groups with 7 in each group.

b)

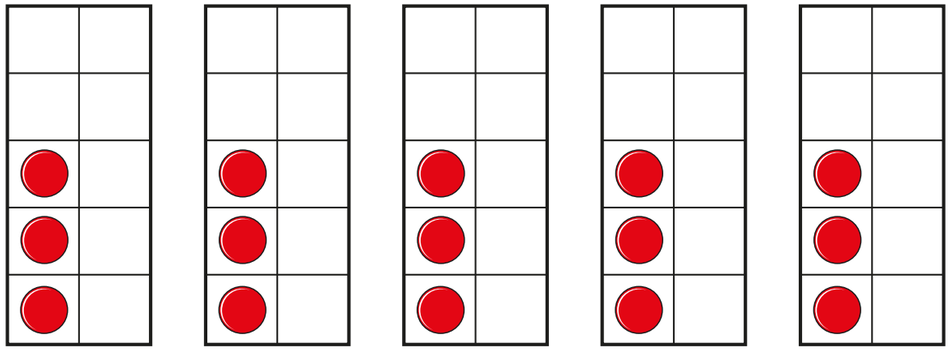

There are 5 equal groups with 3 in each group.

© White Rose Maths 2019

3

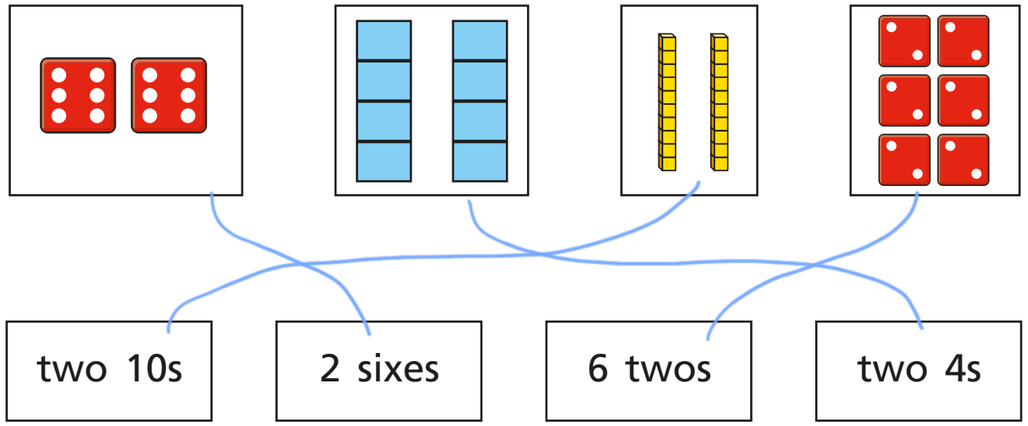

Match the equal groups.

4

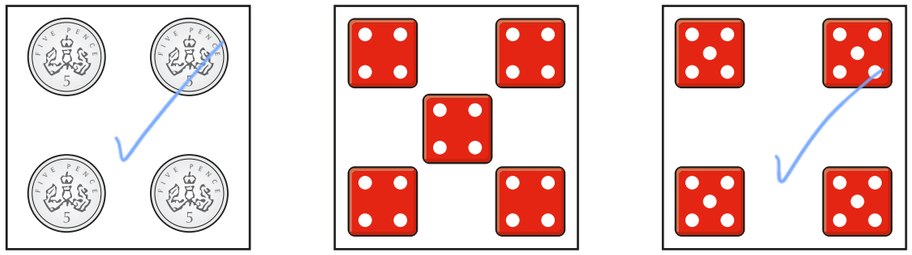

Which pictures represent 4 equal groups with 5 in each group?

Tick your answers.

5

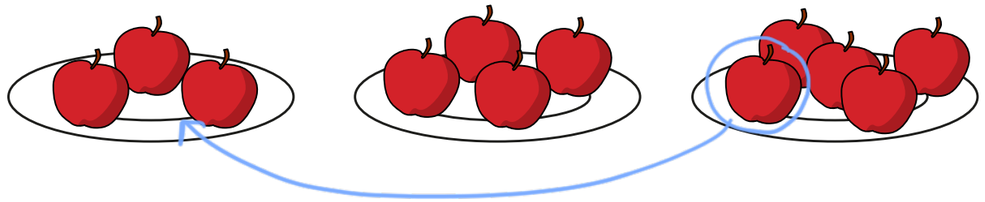

How can Eva make the groups equal?

6 Draw triangles to match each sentence.

a)

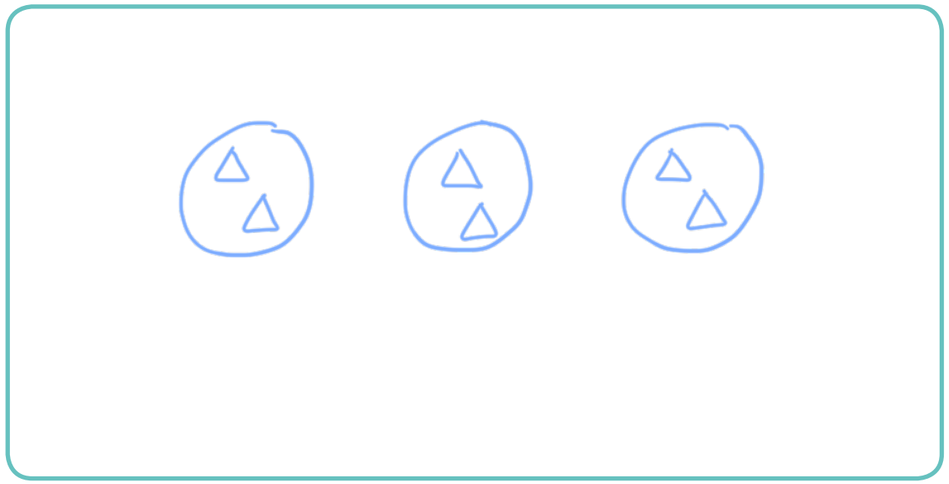

There are 3 equal groups with 2 in each group.

b)

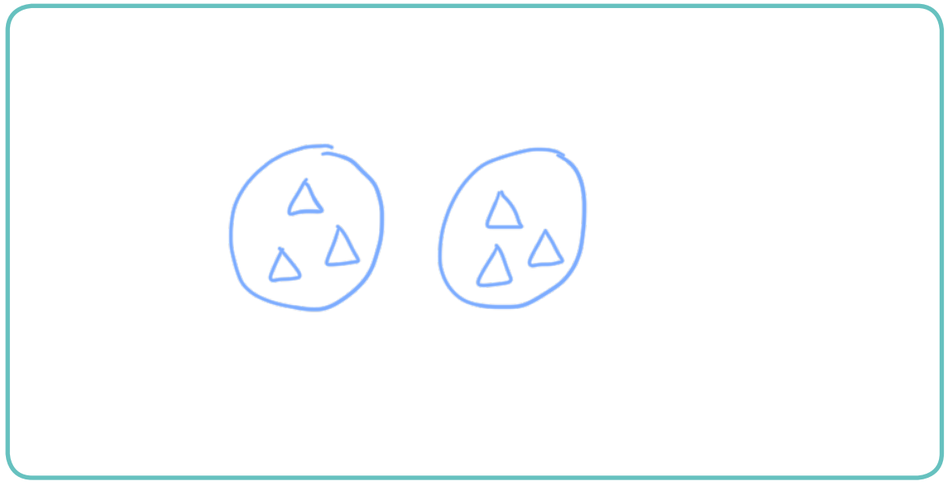

There are 2 equal groups with 3 in each group.

What do you notice about your drawings?

© White Rose Maths 2019