Maths Activity Mats

Which numbers come next?

2 3 4 ☐ ☐

Can you work out the answer?

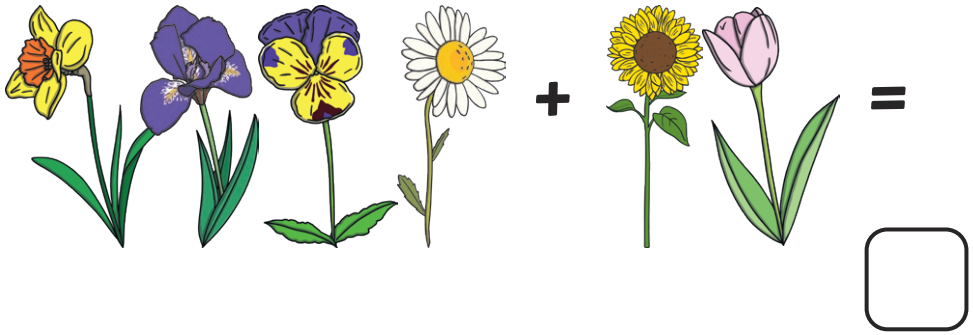

Which activity would you do at night time? Circle it.

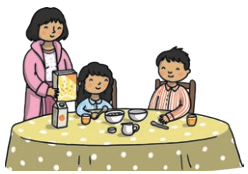

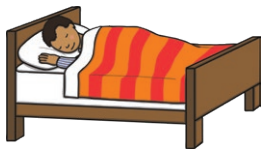

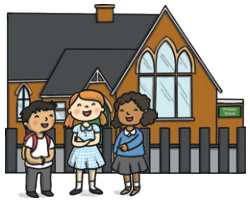

Which picture comes next in the pattern? Circle it.

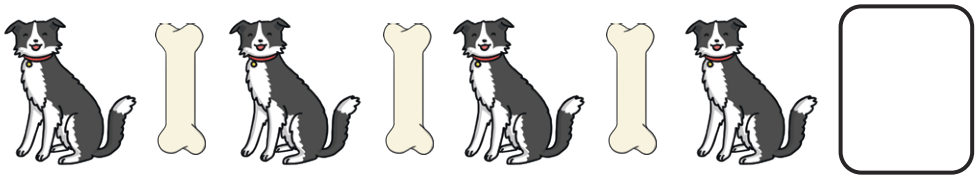

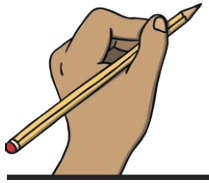

1 2 3 4 5 6 7 8 9 10

visit twinkl.com

Maths Activity Mats

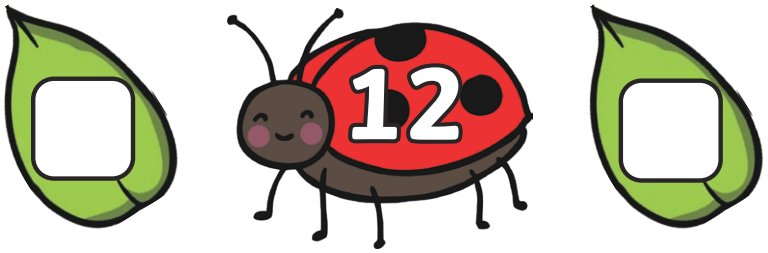

Can you write **one more** and **one less** than 12?

one less

one more

Which shape has **4 sides**? Circle it.

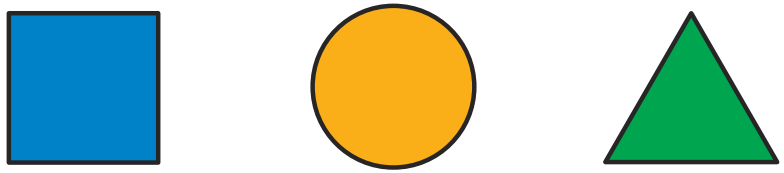

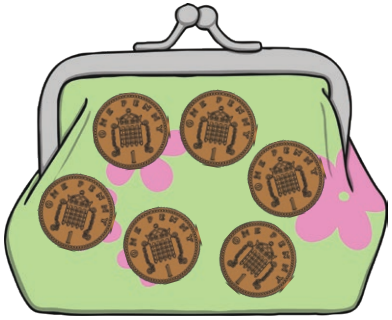

How much money is in the purse?

p

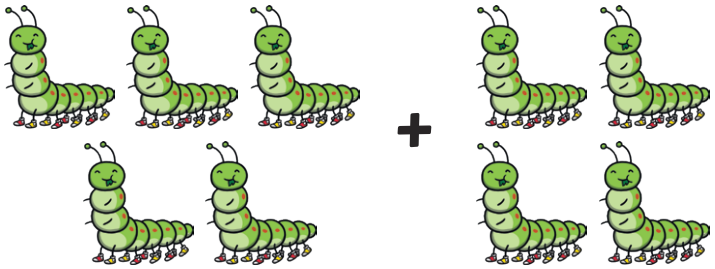

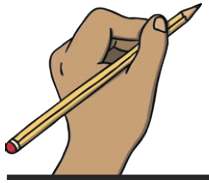

Can you work out the answer?

1 2 3 4 5 6 7 8 9 10

visit twinkl.com

Maths Activity Mats

Which spaceship weighs **more**? Circle it.

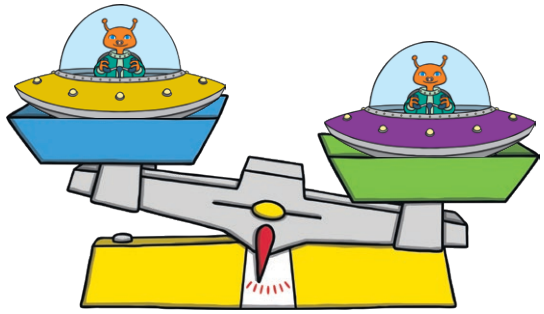

Put the numbers in order from **smallest** to **largest**.

7 10 3

smallest largest

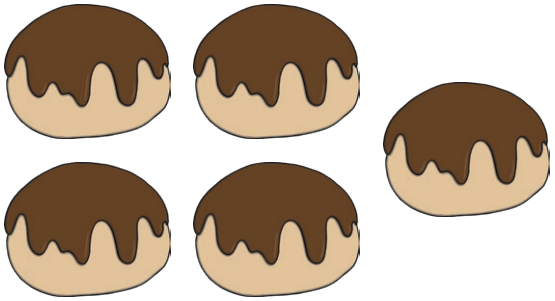

Can you work out the answer?

- 2 =

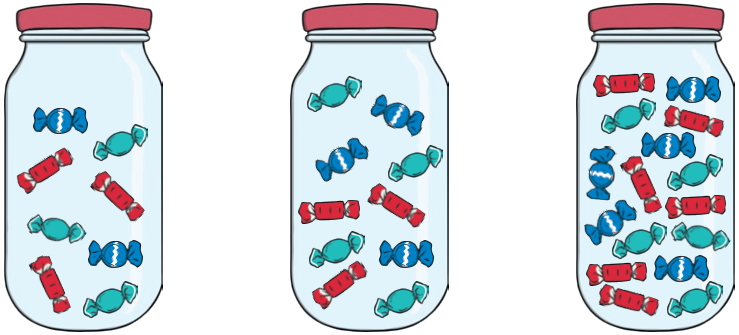

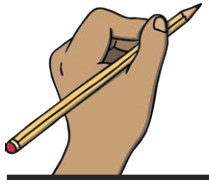

Which jar has 16 sweets? Circle it.

1 2 3 4 5 6 7 8 9 10

visit twinkl.com

Maths Activity Mats

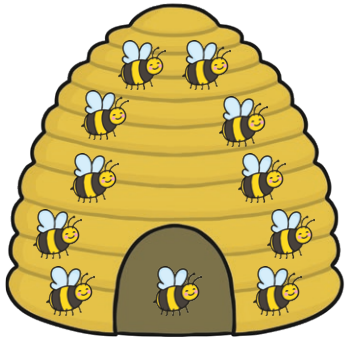

Can you **estimate** how many bees there are?

Count and check.

Can you work out the answer?

4 + 3 =

0 1 2 3 4 5 6 7 8 9 10

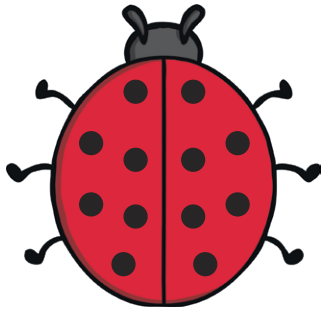

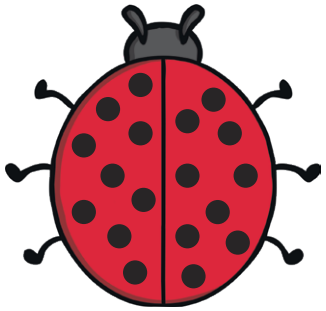

How many spots does each ladybird have?

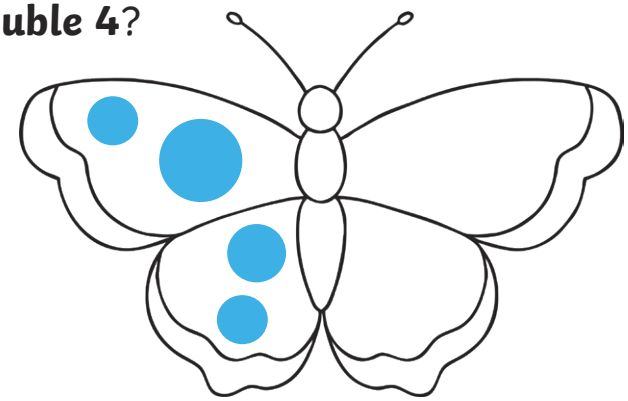

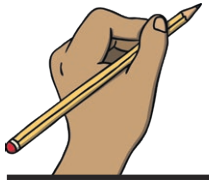

What is **double 4**?

1 2 3 4 5 6 7 8 9 10

visit twinkl.com

Maths Activity Mats

Can you draw a **triangle**?

How many corners does it have? ☐

Which number comes next?

8 9 10 ☐

Can you work out the answer?

6 + 2 = ☐

0 1 2 3 4 5 6 7 8 9 10

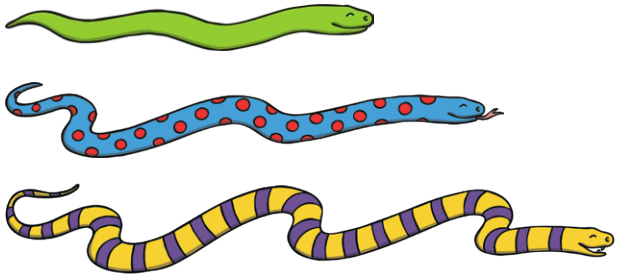

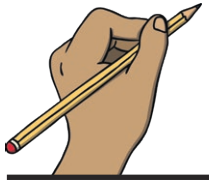

Which snake is the **longest**? Circle it.

1 2 3 4 5 6 7 8 9 10

visit twinkl.com

Maths Activity Mats

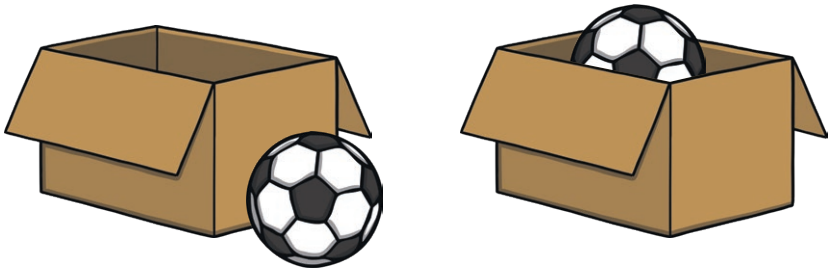

Which picture shows the ball **in the box**? Circle it.

Can you make the glass **half full**?

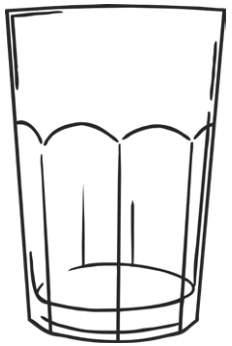

Share **4 cakes** between the **2 teddies**.

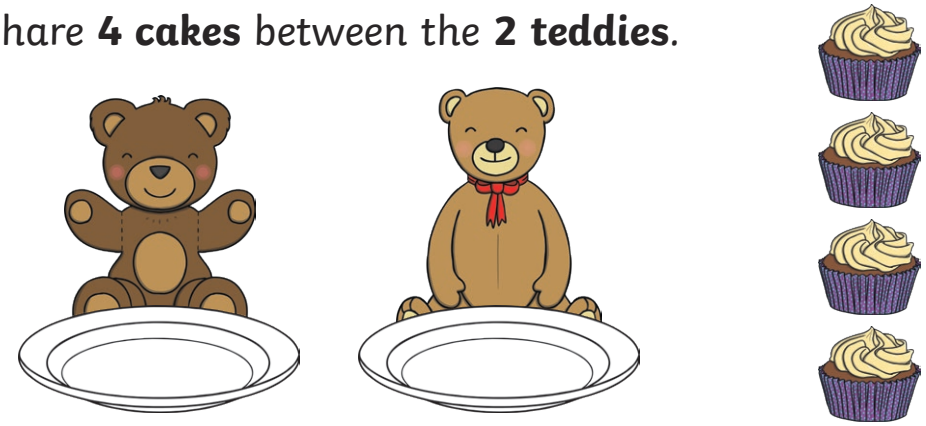

Can you work out the answer?

8 - 3 = ☐

0 1 2 3 4 5 6 7 8 9 10

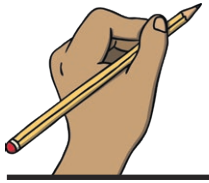

1 2 3 4 5 6 7 8 9 10

visit twinkl.com