Measure capacity (2)

1 How much water is there in each jug?

a)

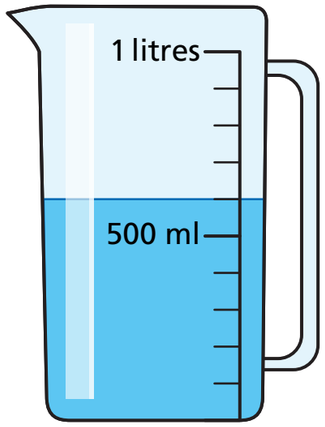

600 ml

b)

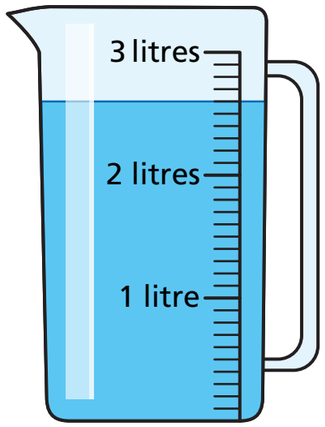

2 l and 600 ml

c)

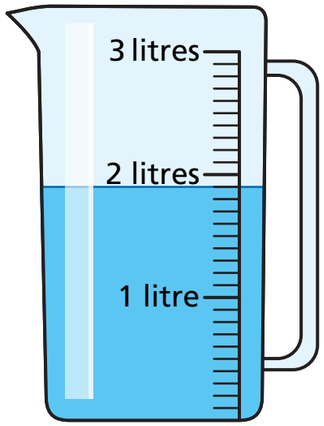

1 l and 900 ml

d)

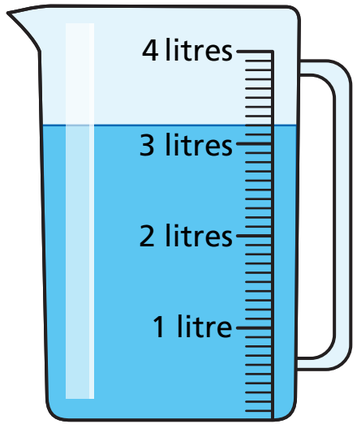

3 l and 200 ml

2 The capacity of each bottle is shown on the label.

Each bottle is full of liquid.

The bottles are emptied into jugs.

Draw a line on each jug to show where the liquid will reach.

a)

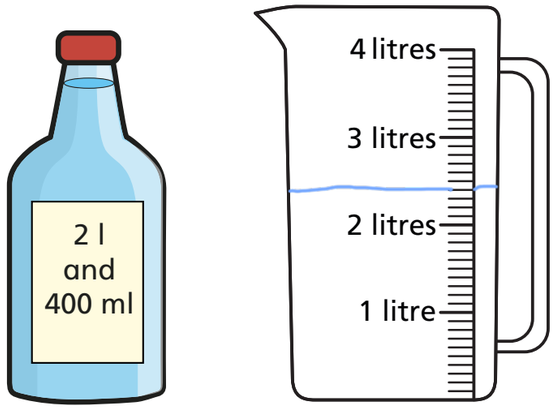

b)

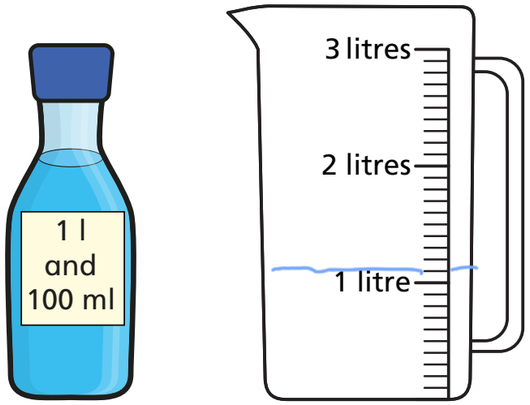

c)

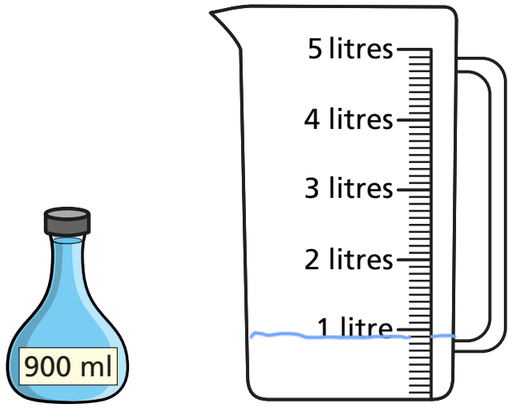

© White Rose Maths 2020

3 How much water is there in each container?

a)

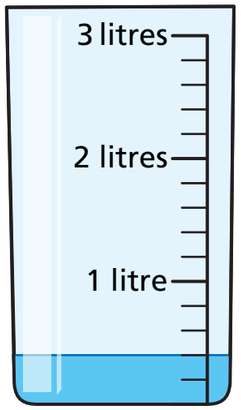

400 ml

c)

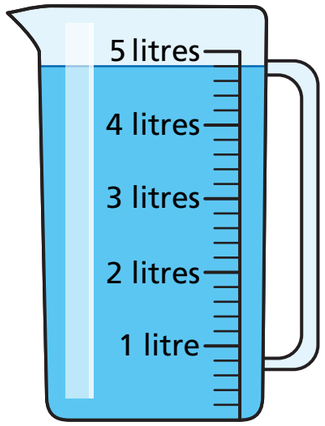

4 l and 800 ml

b)

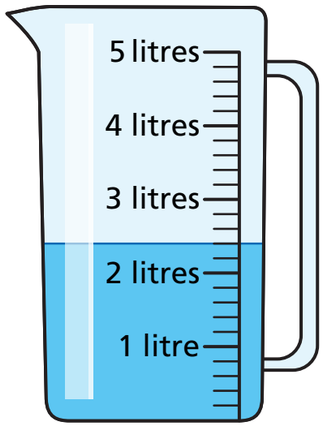

2 l and 400 ml

d)

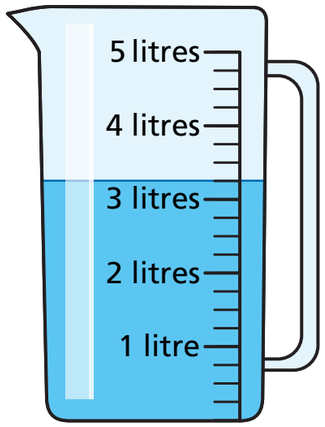

3 l and 250 ml

How did you work out what each interval on the scales represents?

4

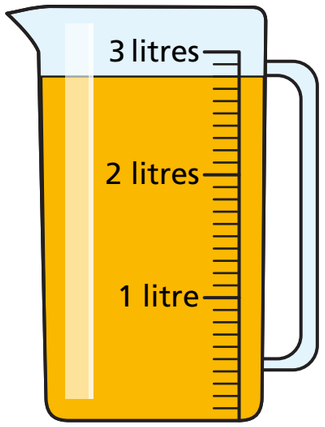

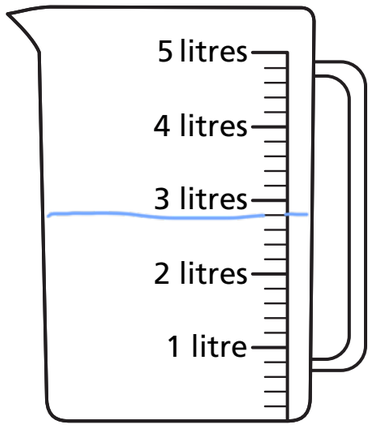

Mo has some orange juice in a jug.

He pours it into another jug.

Draw a line on the jug to show where the orange juice will reach.

What do you notice?

5 Different bottles hold different amounts of liquids.

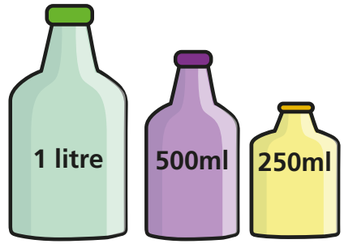

Dexter

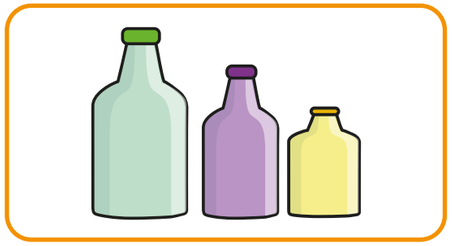

Eva

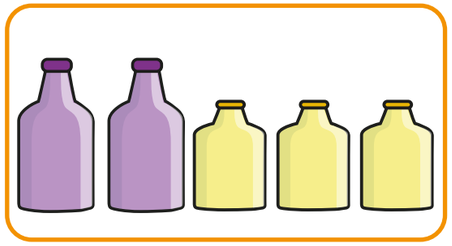

Who has more liquid? Circle your answer.

Dexter **Eva** **they have the same**

Talk about it with a partner.

© White Rose Maths 2020