Describe position (1)

1

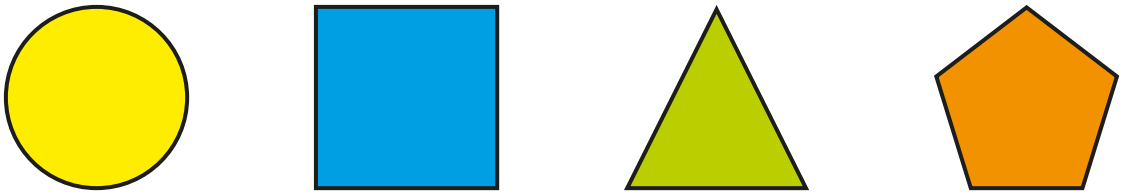

Here are some shapes.

Use the words to complete the sentences.

left	right

a) The circle is to the _____ of the square.

b) The pentagon is to the _____ of the triangle.

c) The triangle is to the _____ of the circle.

d) The square is to the _____ of the pentagon.

2

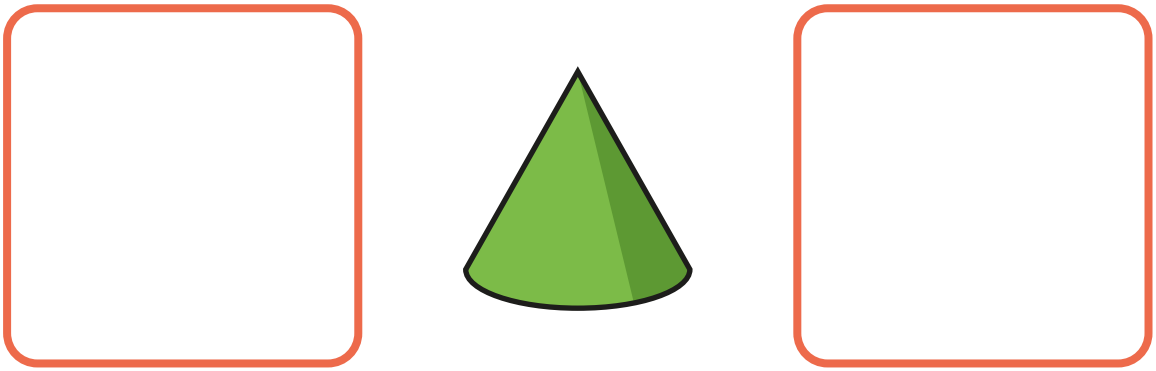

Here is a cone.

a) Draw a circle to the left of the cone.

b) Draw a triangle to the right of the cone.

3 Give your partner directions to move around the classroom.

Use the word bank.

forwards	backwards	left	right

4 Ron is playing at the park.

	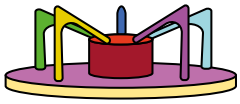 roundabout	
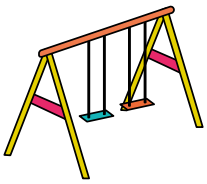 swings	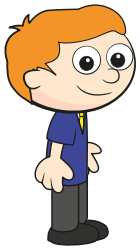	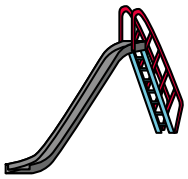 slide
	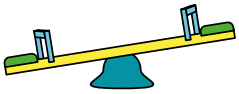 see-saw	

Use the words to complete the sentences.

forwards | backwards | left | right

a) If Ron walks _____ he will get to the slide.

b) If Ron walks to his _____ he will get to the see-saw.

c) If Ron walks _____ he will get to the swings.

© White Rose Maths 2020