Partitioning numbers

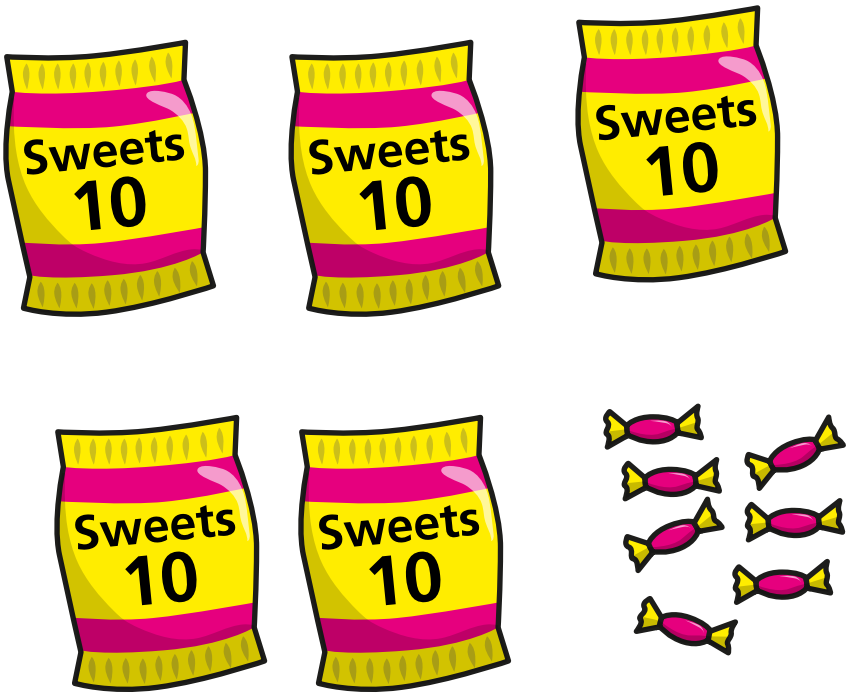

1 Here are some sweets.

Complete the sentences.

There are ☐ bags of 10 sweets.

There are ☐ individual sweets.

There are ☐ sweets altogether.

2

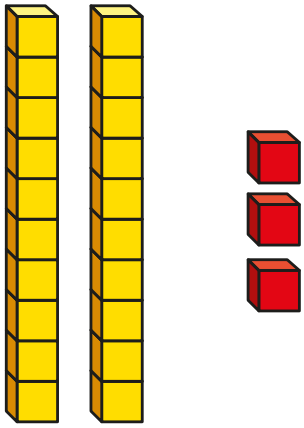

The base 10 show the number 23

Complete the sentence.

23 has ☐ tens and ☐ ones.

How do you know?

3 Complete the sentences.

a) 49 has ☐ tens and ☐ ones.

b) 92 has ☐ tens and ☐ ones.

c) 60 has ☐ tens and ☐ ones.

4

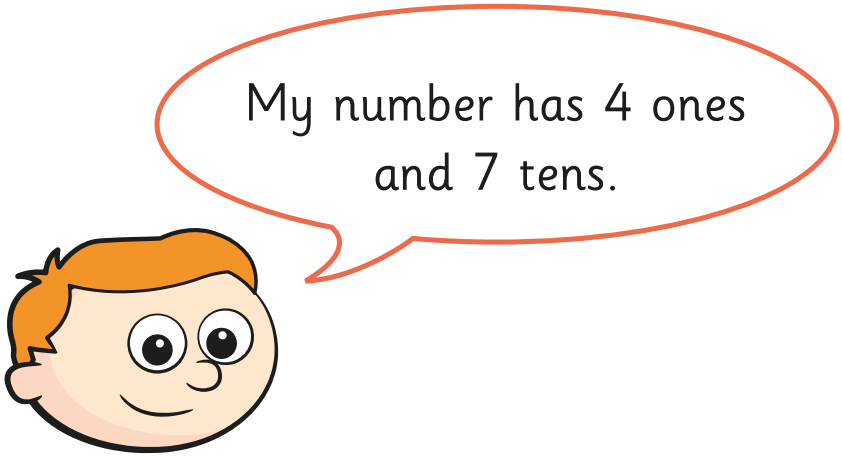

Ron is thinking of a number.

What number is Ron thinking of? ☐

5 Fill in the missing numbers.

a) ☐ is greater than 57

b) ☐ is less than 41

c) ☐ is greater than 28 but less than 36

d) 65 is greater than ☐

How many tens and ones does each of your numbers have?

© White Rose Maths 2020