Compare number sentences

1 Draw counters to show each addition.
Use two different colours.

a)

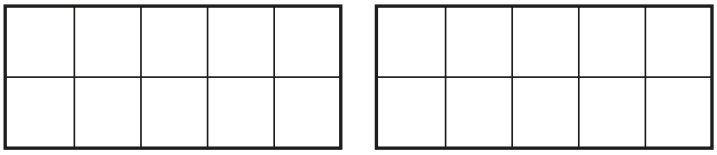

9 + 3

b)

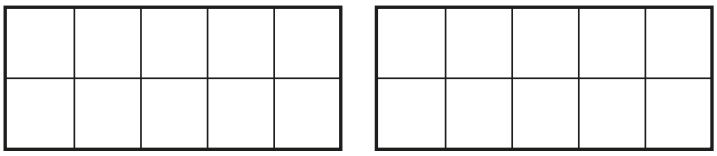

6 + 7

c)

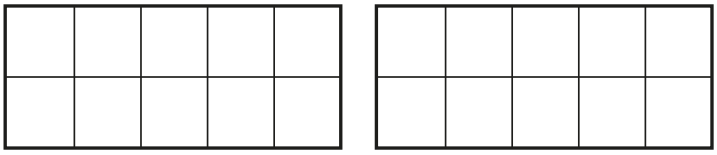

11 + 2

d) Write the missing phrase.

less than | greater than | equal to

9 + 3 is _____ 6 + 7

11 + 2 is _____ 9 + 3

6 + 7 is _____ 11 + 2

2 Cross out counters to show each subtraction.

14 – 5

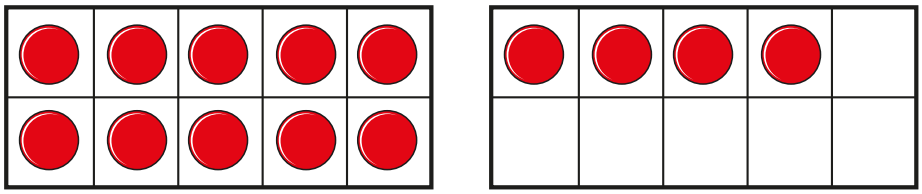

15 – 6

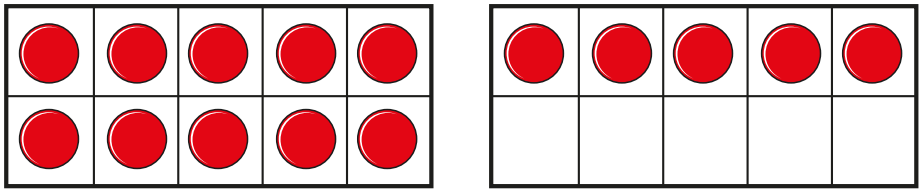

Write the missing phrase.

less than | greater than | equal to

14 – 5 _____ 15 – 6

3 Write <, > or = to compare the number sentences.

a) 12 + 3 ◯ 12 – 3

b) 17 – 4 ◯ 17 – 6

c) 13 + 6 ◯ 6 + 13

d) 14 – 4 ◯ 1 + 0

Did you have to work them all out?

4 Complete the number sentence.

□ + □ = □ – □

How many ways can you complete the number sentence?

© White Rose Maths 2019