Subtraction – crossing 10 (1)

1

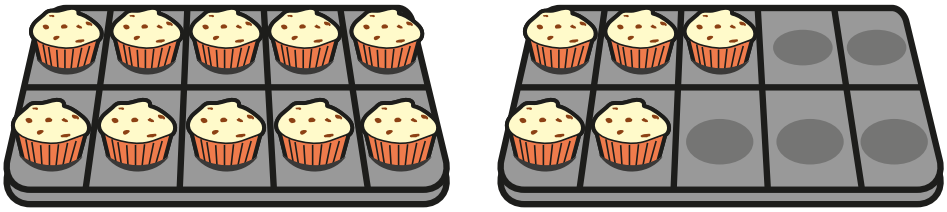

Rosie has 15 cakes.

Her friends eat 6 cakes.

How many cakes does Rosie have left?

☐ – ☐ = ☐

Rosie has ☐ cakes left.

2

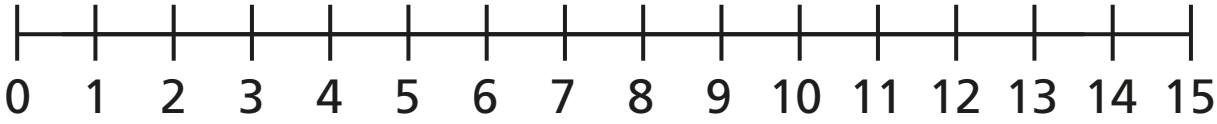

Jack has 13 stickers.

He gives 7 stickers to Dora.

How many stickers does Jack have left?

☐ – ☐ = ☐

Jack has ☐ stickers left.

3 Ron and Eva have worked out 12 – 5 on a number line.

Ron's method

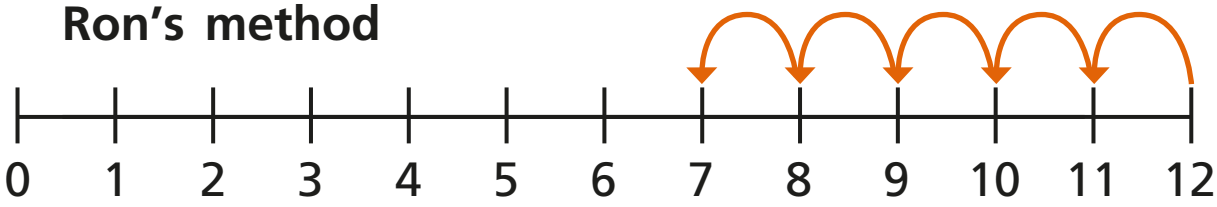

Eva's method

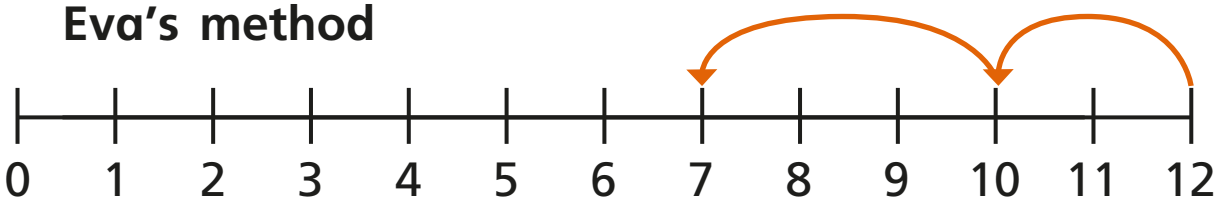

a) What is the same and what is different?

b) Use Eva's method to complete the subtractions.

12 – 6 = ☐

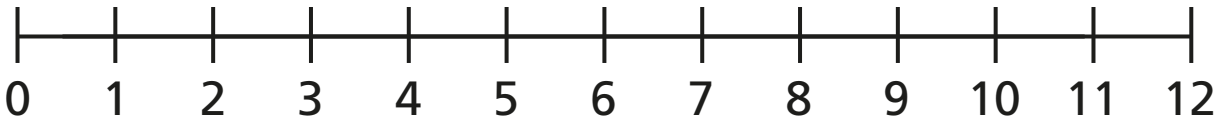

15 – 8 = ☐

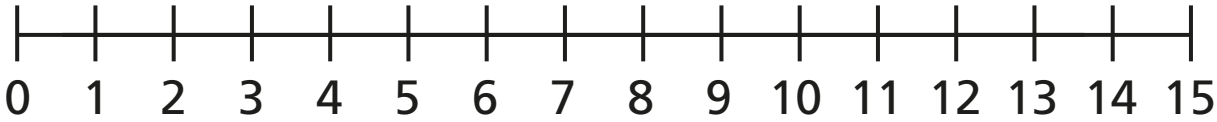

14 – 9 = ☐

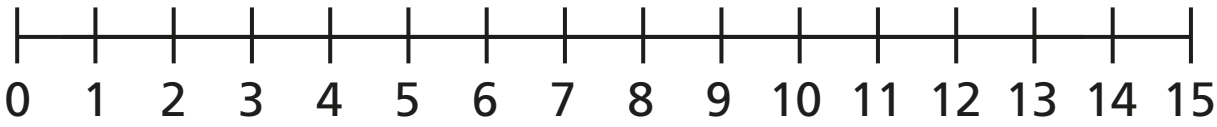

4 Fill in the missing numbers.

14 – ☐ = 8

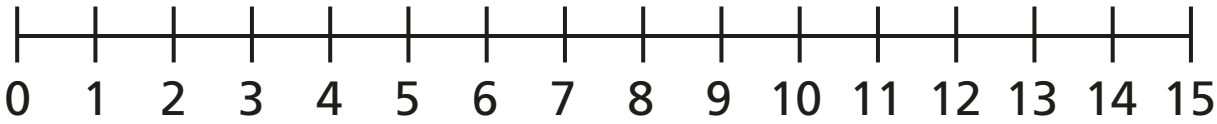

☐ – 6 = 7

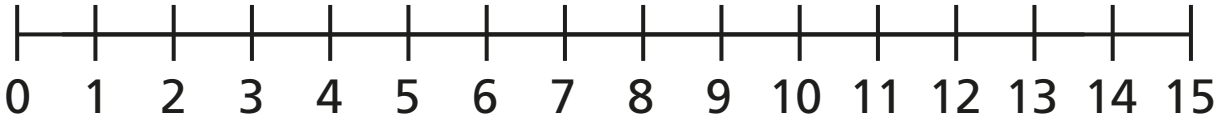

© White Rose Maths 2019