Carnivore, Herbivore or Omnivore?

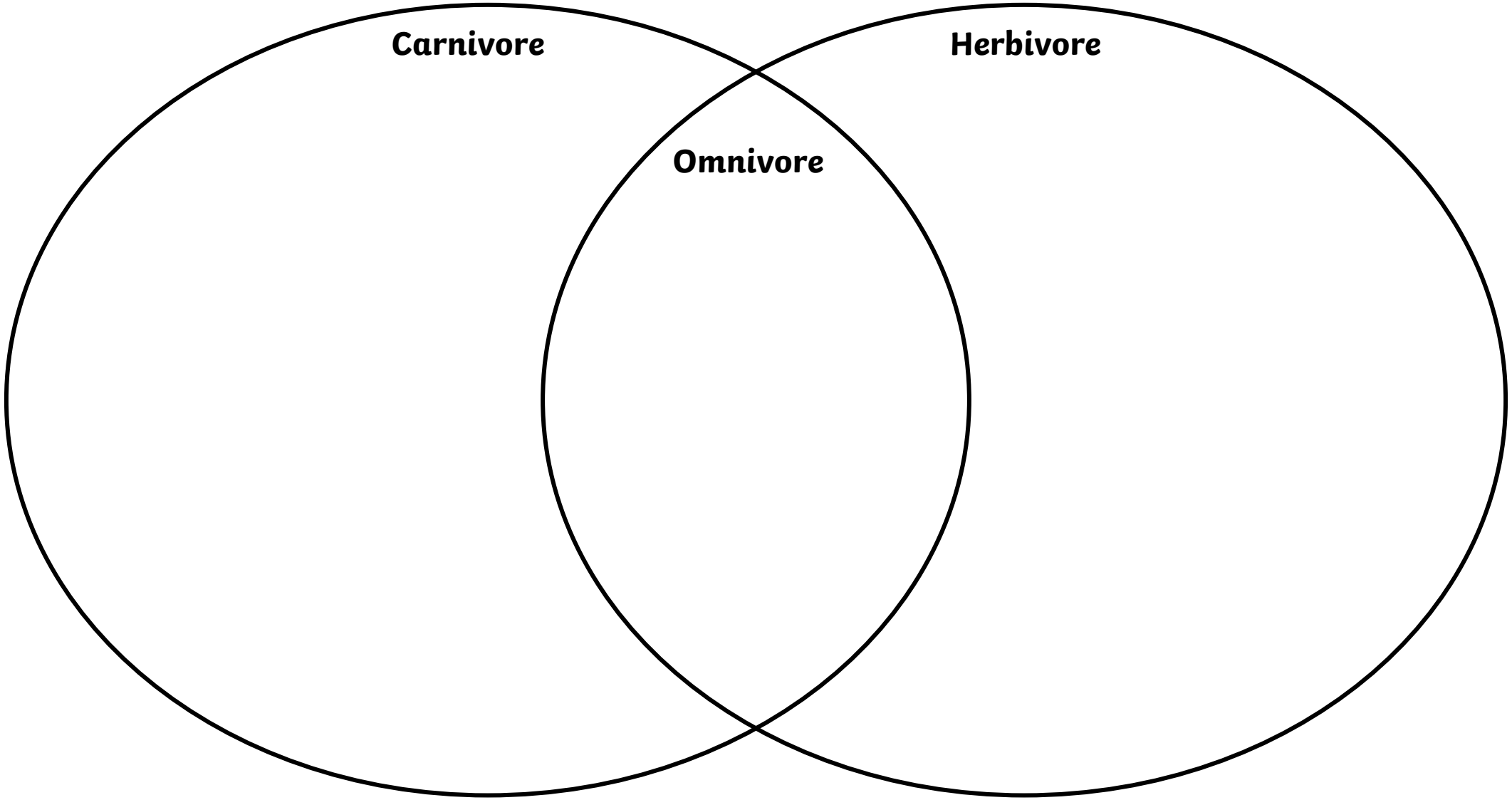

Sort the creatures into the correct section of the Venn diagram below.

visit twinkl.com

Carnivore, Herbivore or Omnivore?

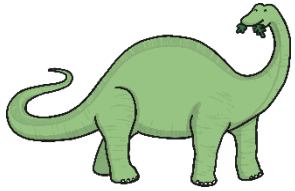 Apatosaurus	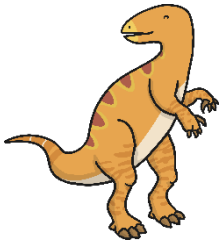 Iguanodon	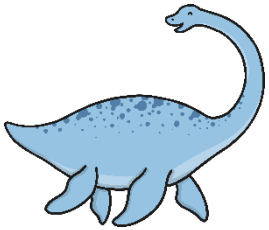 Plesiosaur	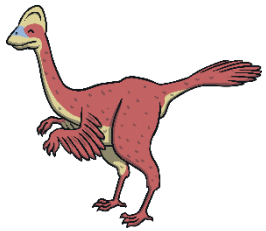 Oviraptor
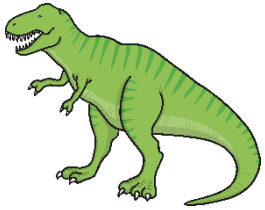 Tyrannosaurus Rex	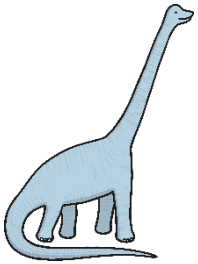 Brachiosaurus	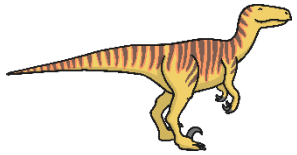 Velociraptor	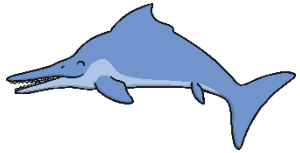 Ichthyosaur
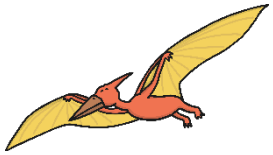 Pterodactyl	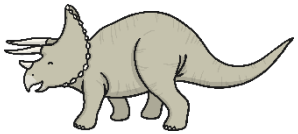 Triceratops	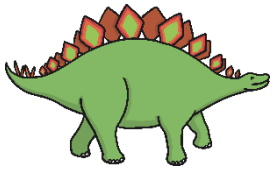 Stegosaurus	

visit twinkl.com